Non-calculator Exam Questions

NCFE

1.

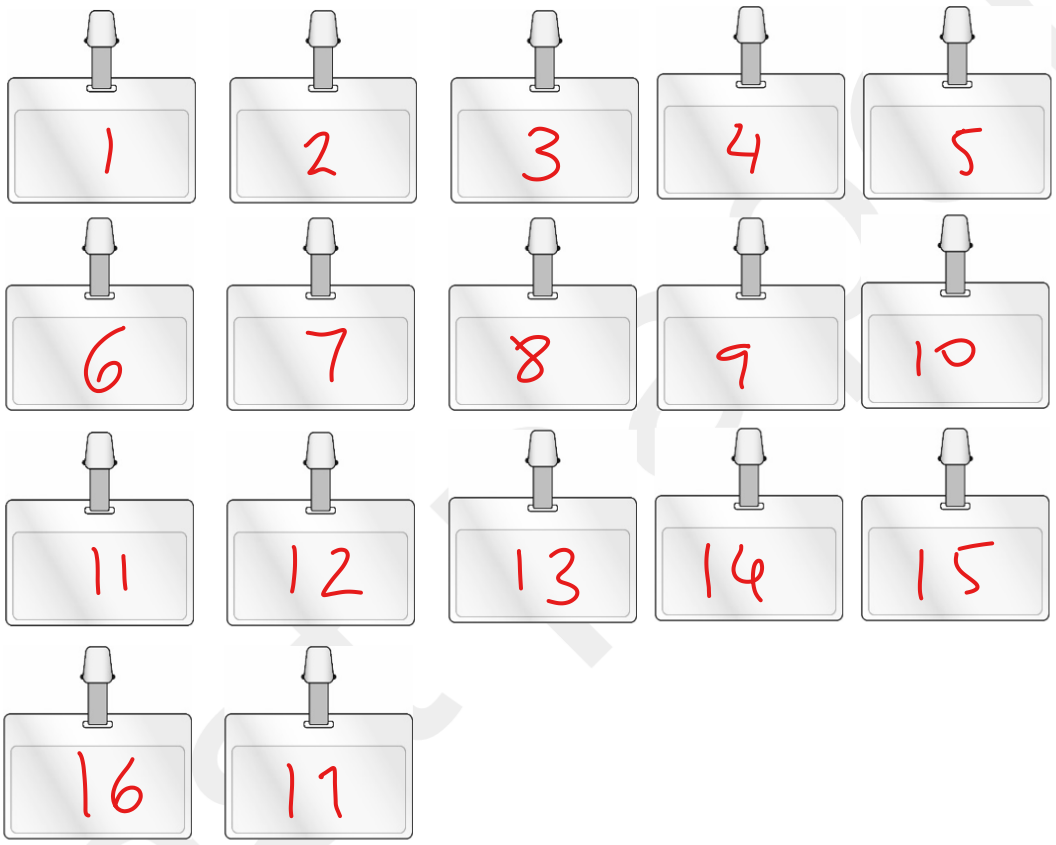

Alex needs 16 name badges for the museum workers.

He has these name badges.

Does Alex have enough badges?

Give a reason for your answer.

[2 marks]

Yes, he has 17.

2.

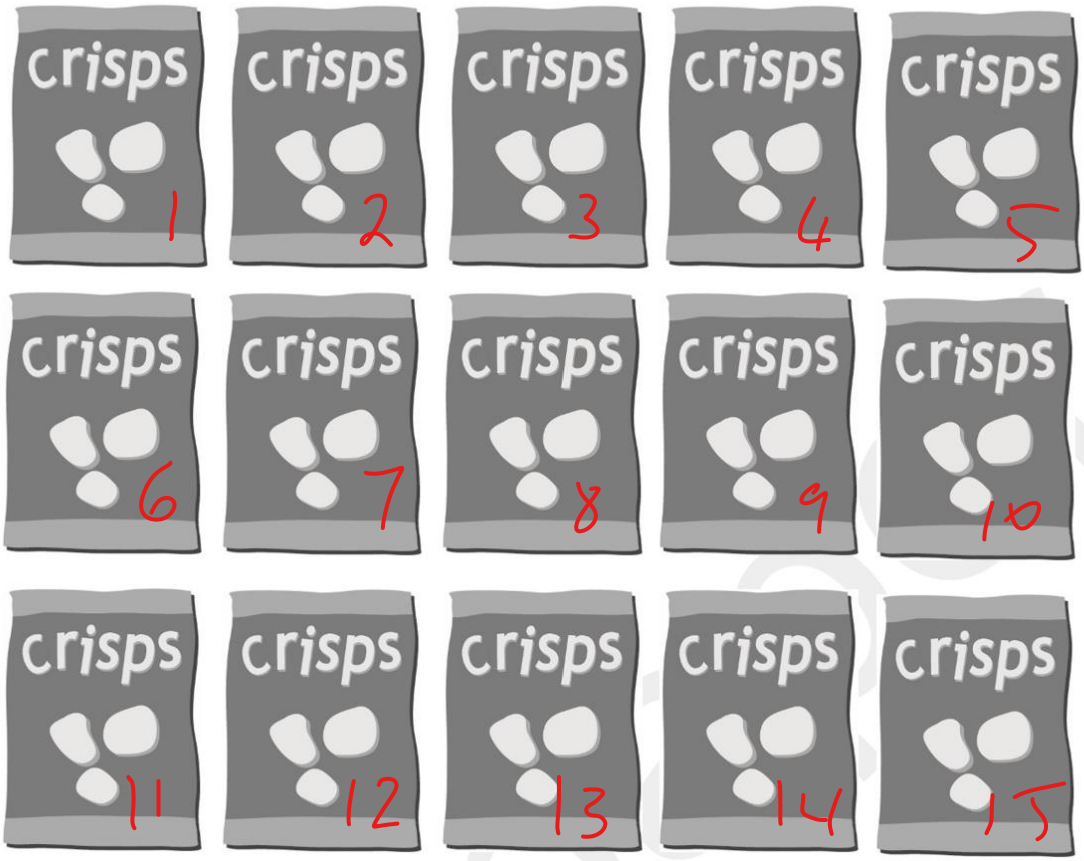

Evie puts these bags of crisps on the counter.

She thinks she put more than 14 bags of crisps on the counter.

Is Evie correct?

Give a reason for your answer.

[2 marks]

Yes, she put 1 more than 14.

past paper

3.

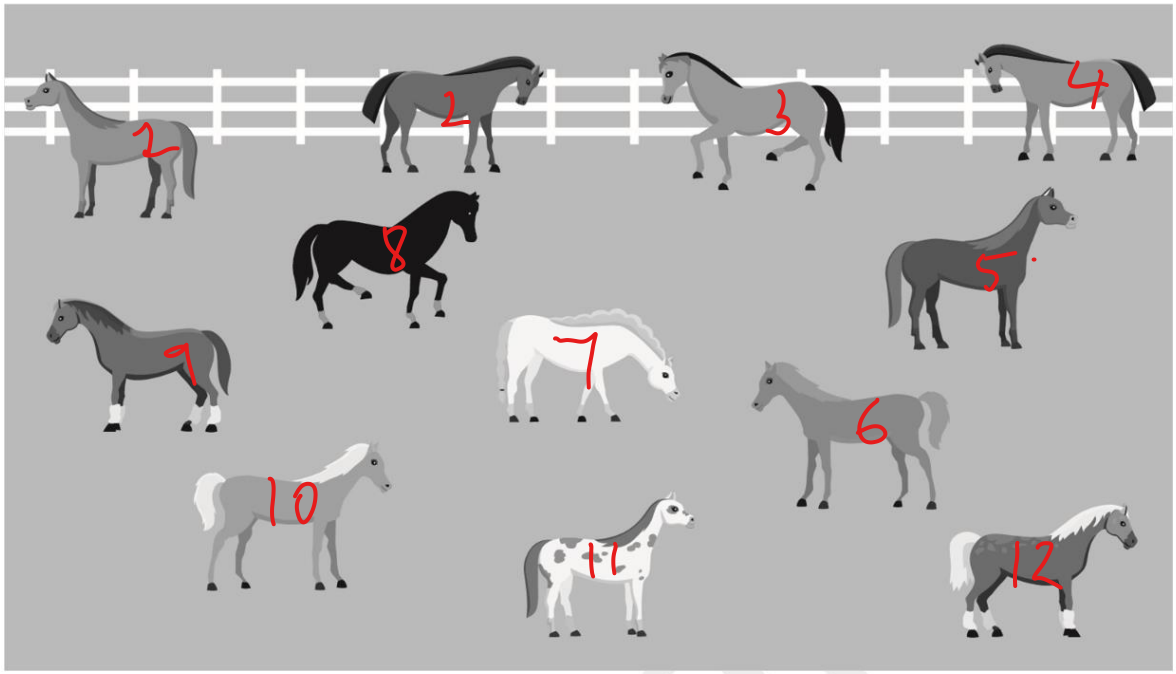

Dylan sees these horses in a field.

How many horses are there?

[1 mark]

12

Calculator Exam Questions

Edexcel

1.

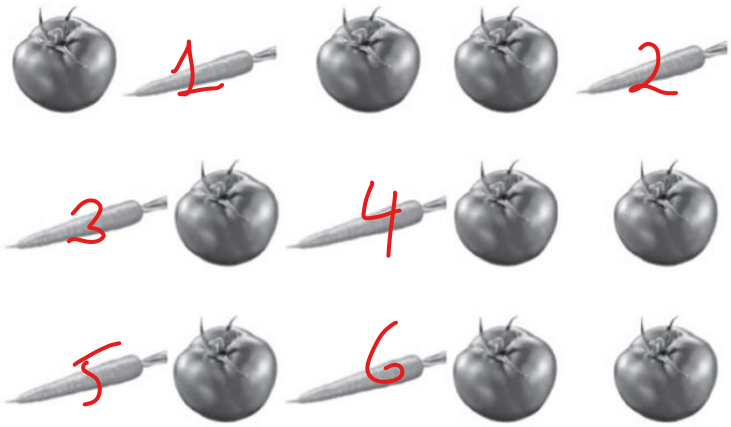

Lela has some carrots and some tomatoes.

How many carrots does Lela have? **(1)**

Show your answer in the box below.

6

2.

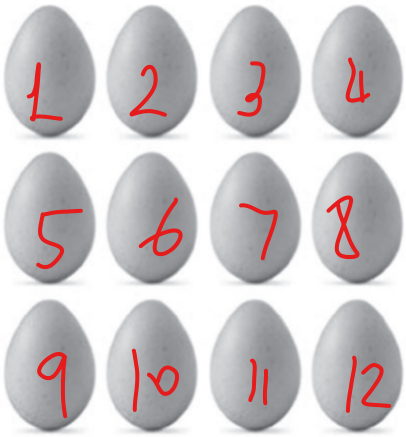

Lela needs 15 eggs to make cakes.
She has these eggs.

Does she have enough eggs to make the cakes?

Show why you think this. **(2)**

Show your answer in the box below.

No, she has only 12 eggs.

12 eggs

Tick (✔) the correct answer.

Yes ( ) No (✔)

NCFE

3.

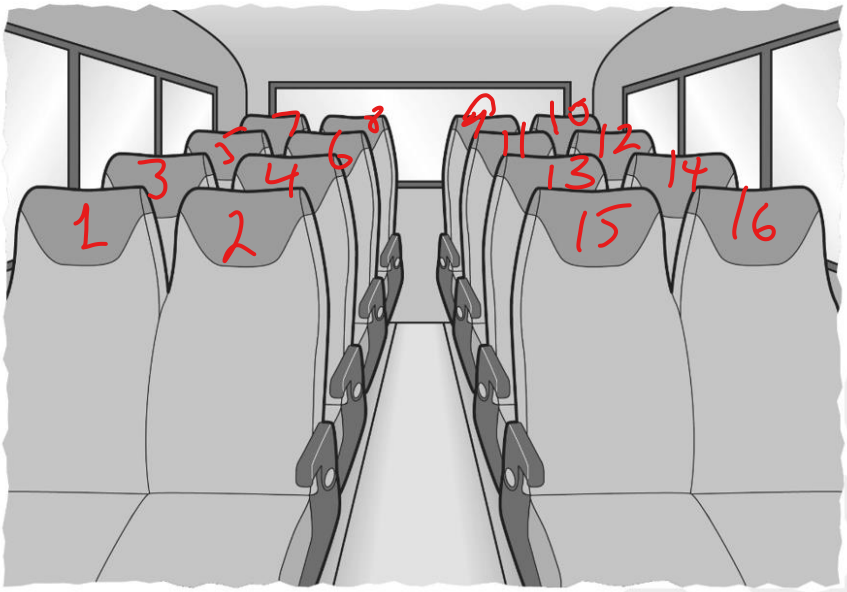

Liz looks at the seats on the bus.

These seats are empty.

How many seats are empty?

[1 mark]

16

4.

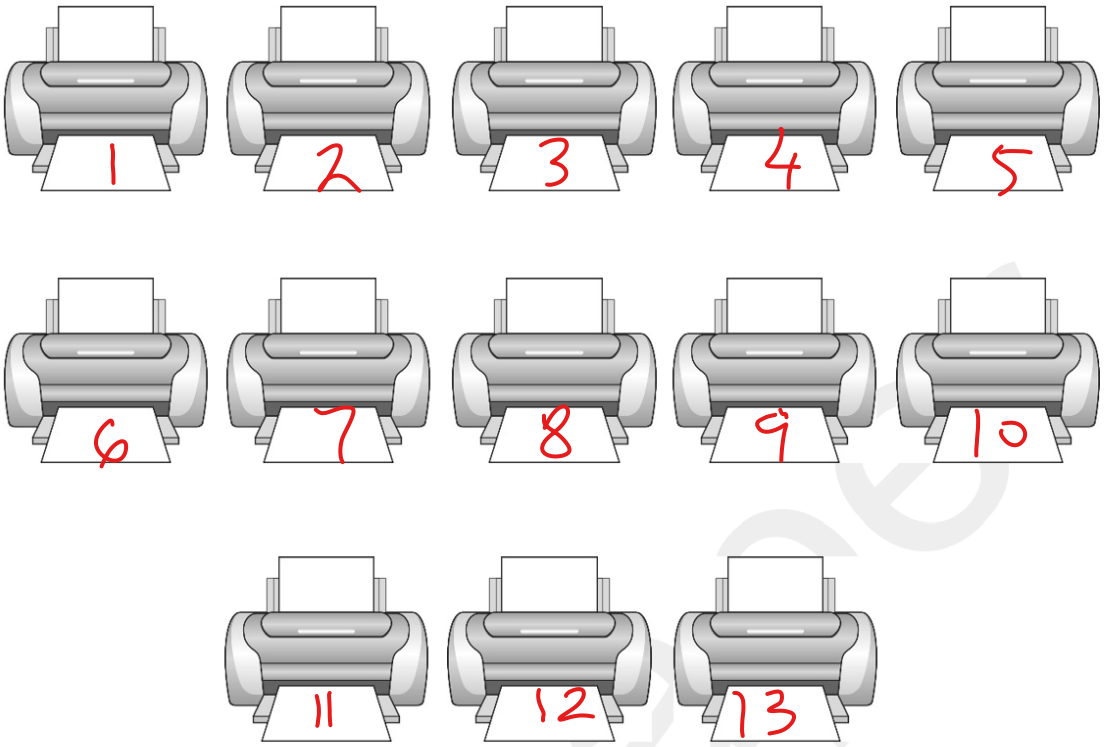

Fez also buys a printer.

How many printers are there?

[1 mark]

13

5.

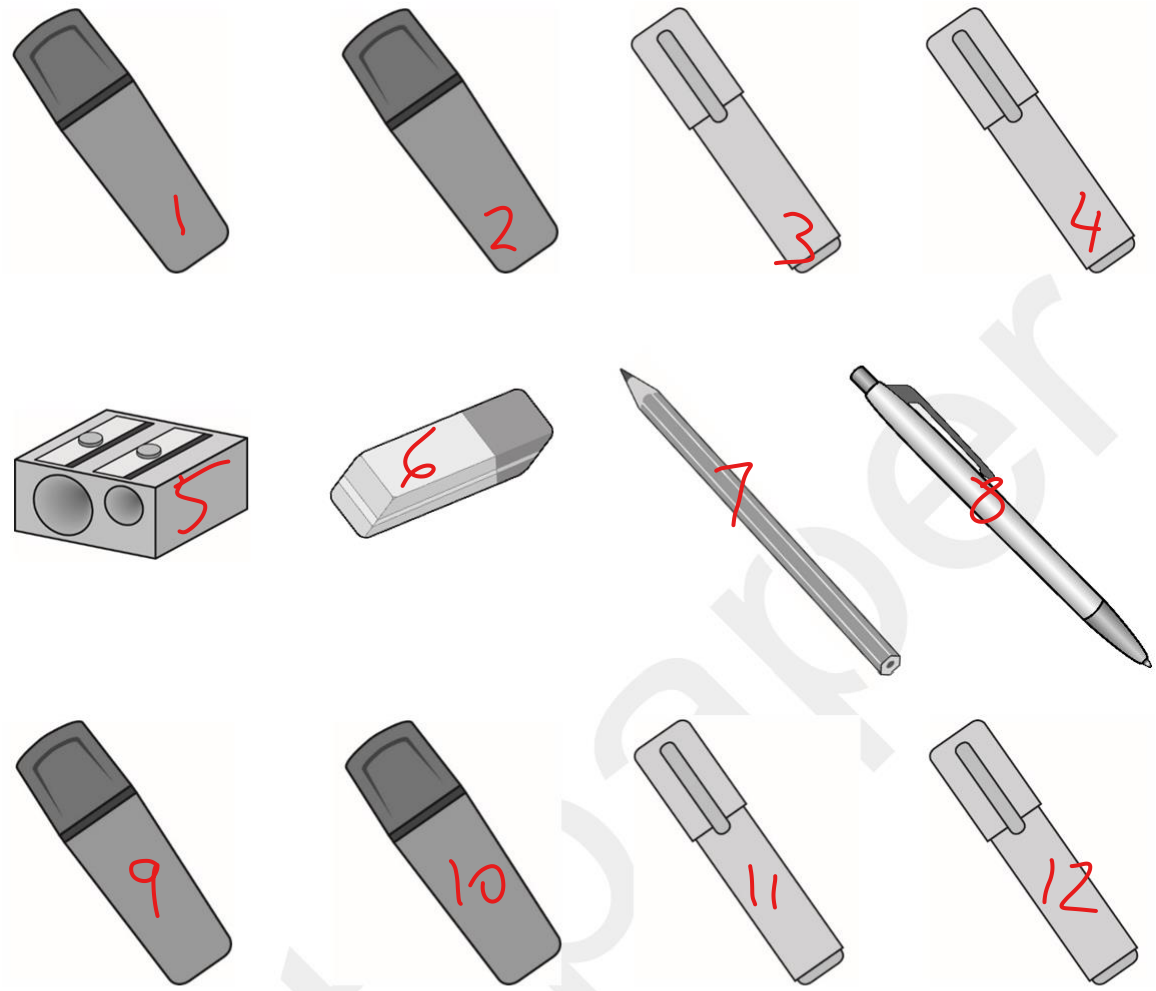

Rosie puts these items in her pencil case.

How many items does she put in her pencil case?

[1 mark]

12

past paper

City and Guilds

6.

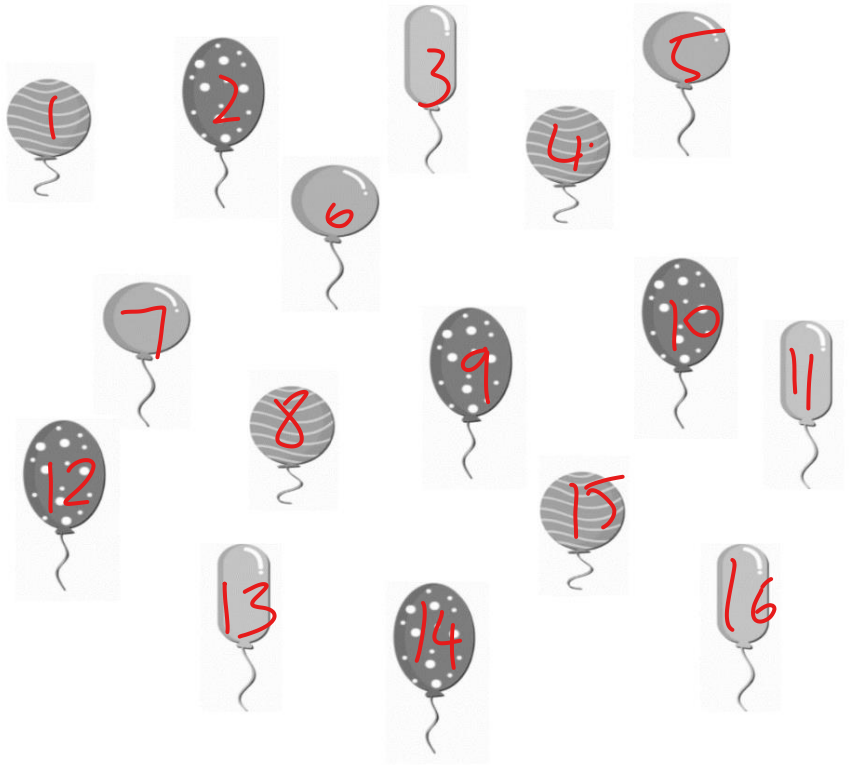

Count the balloons.

How many balloons are there?

16 balloons **1 mark**

Open Awards

7.

(1 mark)

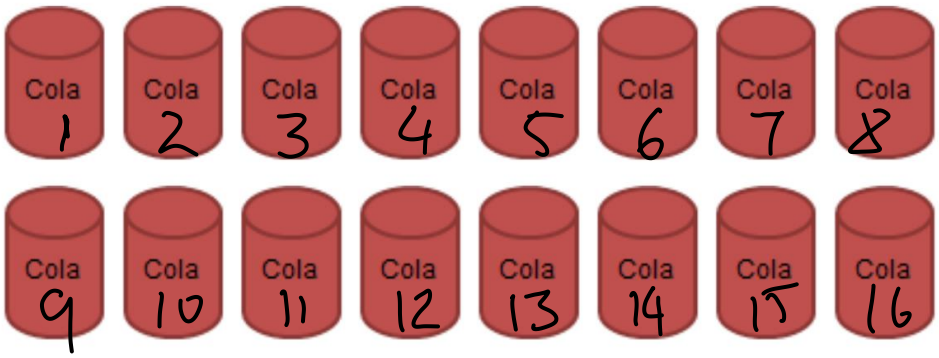

How many cans of cola are there?

16