Non-calculator Questions

NCFE

1.

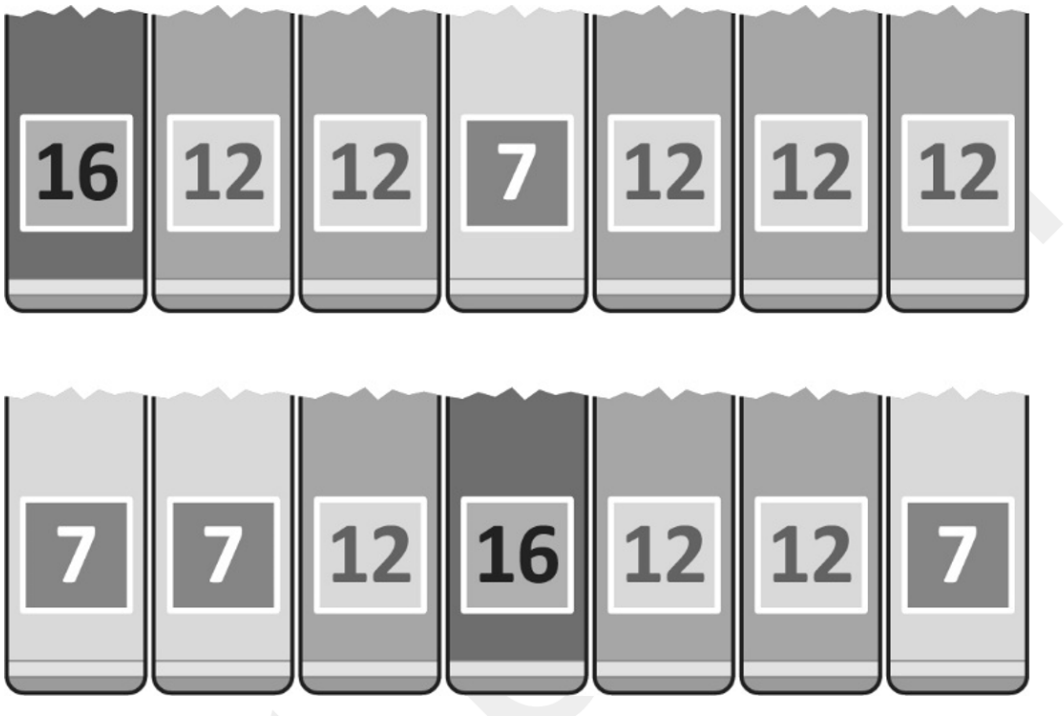

Fez looks at some of the games.

Each one shows the number of levels in the game.

Tick (✓) the games that have 16 levels.

[1 mark]

City & Guilds

2.

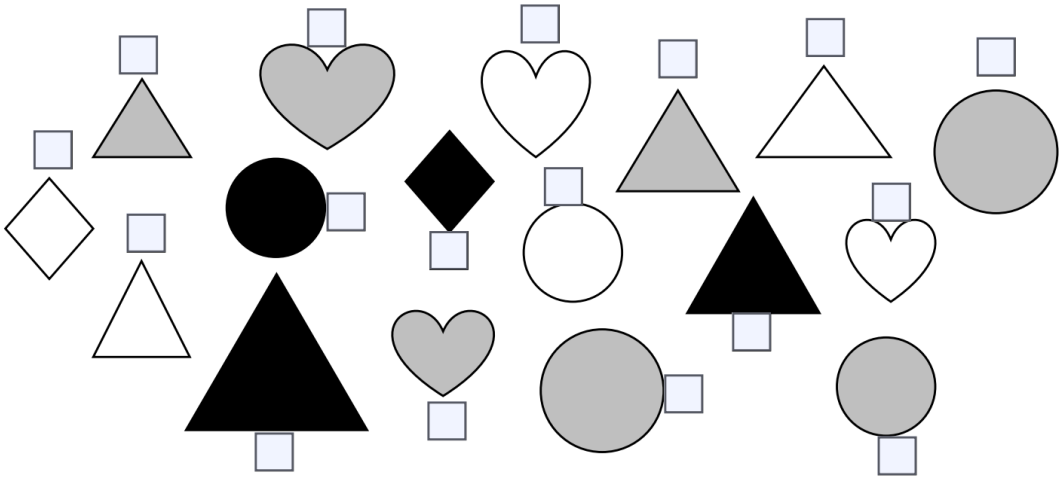

The craft shop has these shapes to make into gift tags.

The owner wants to use the circle shapes.

Show which shapes she will use.
Tick them.

1 mark

3.

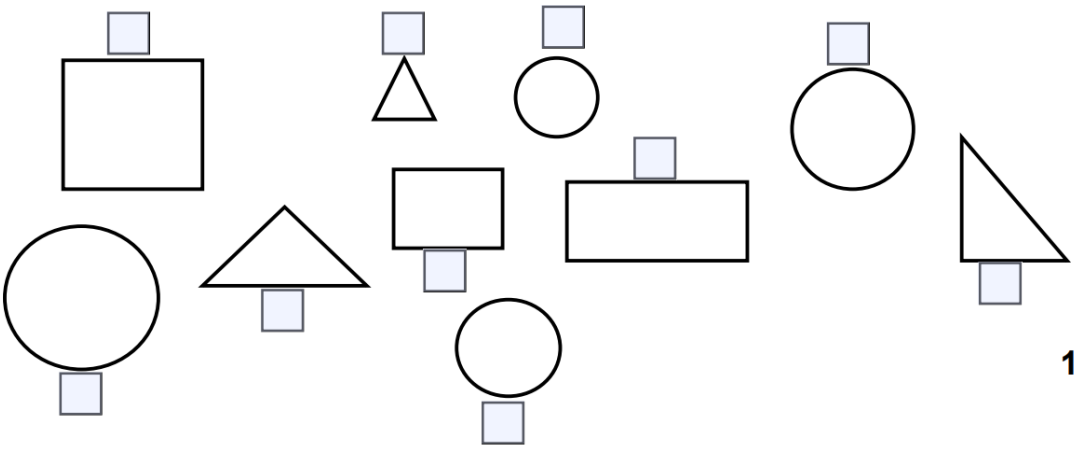

Tick all the triangles.

1 mark

4.

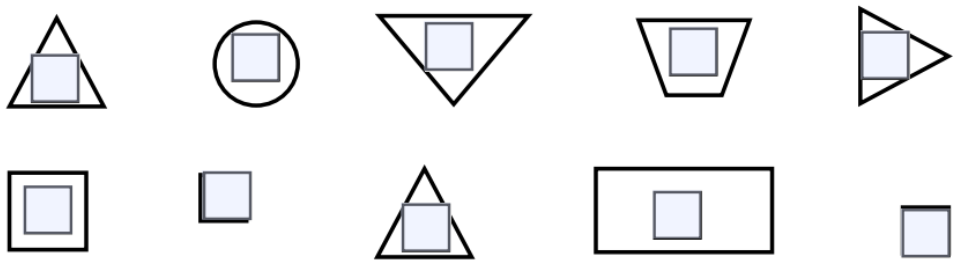

Tick all the triangles.

1 mark

Calculator Questions

Edexcel

1.

This is a swimming pool ticket. 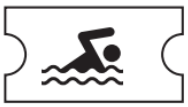

This is a gym ticket. 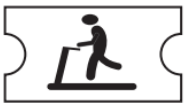

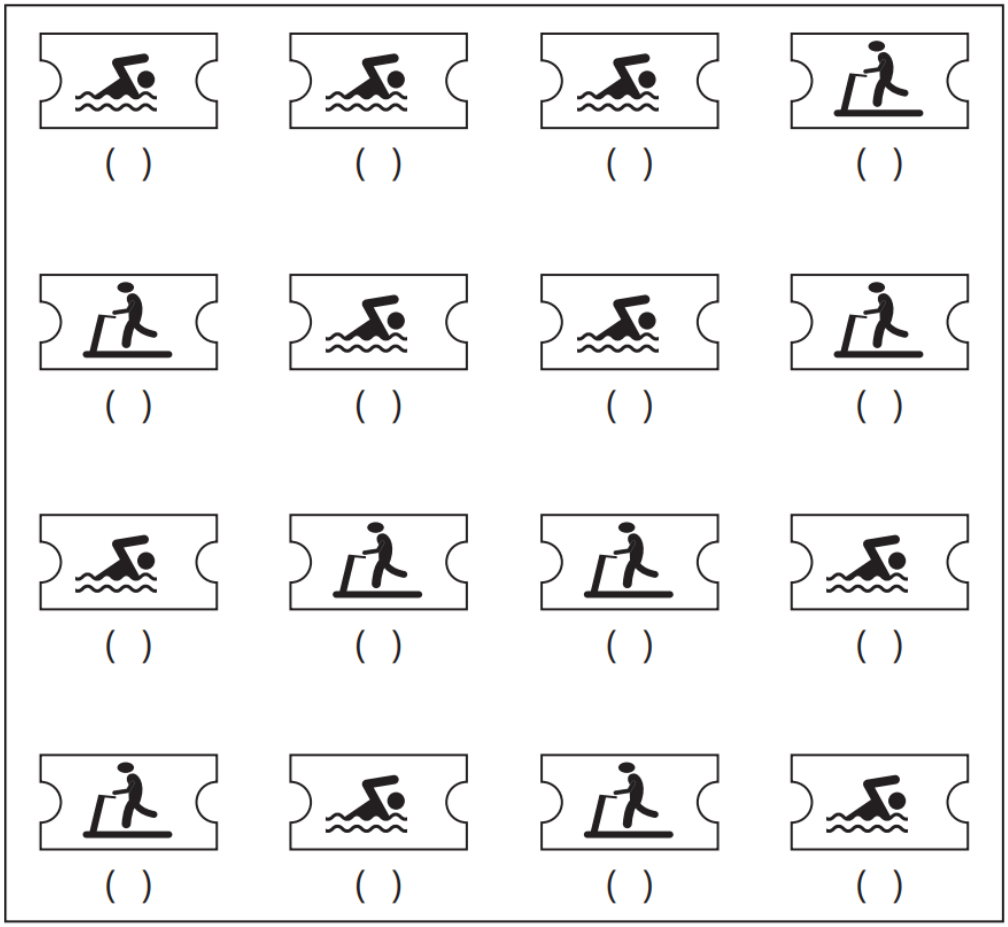

Rita has tickets in a box.

Which are the swimming pool tickets in the box? **(1)**

Tick (✔) all the correct tickets.

NCFE

2.

Dan wants a bike with big wheels.

Tick (✓) all of the bikes he could buy.

[2 marks]

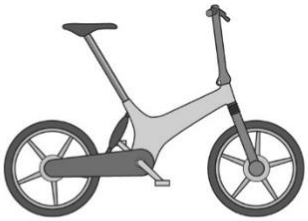

A ( )

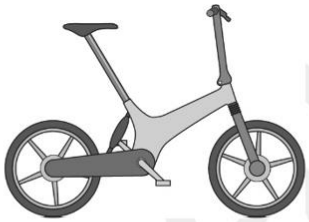

B ( )

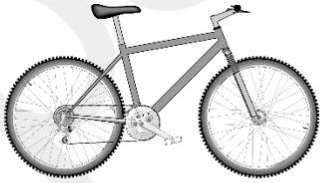

C ( )

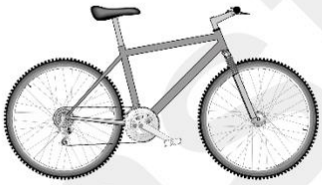

D ( )

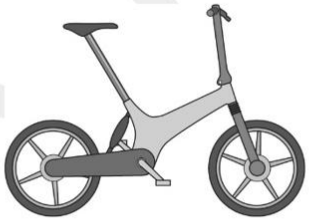

E ( )

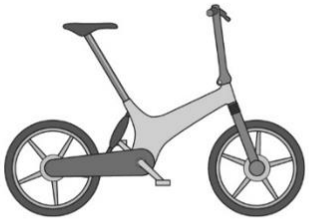

F ( )

ast paper

3.

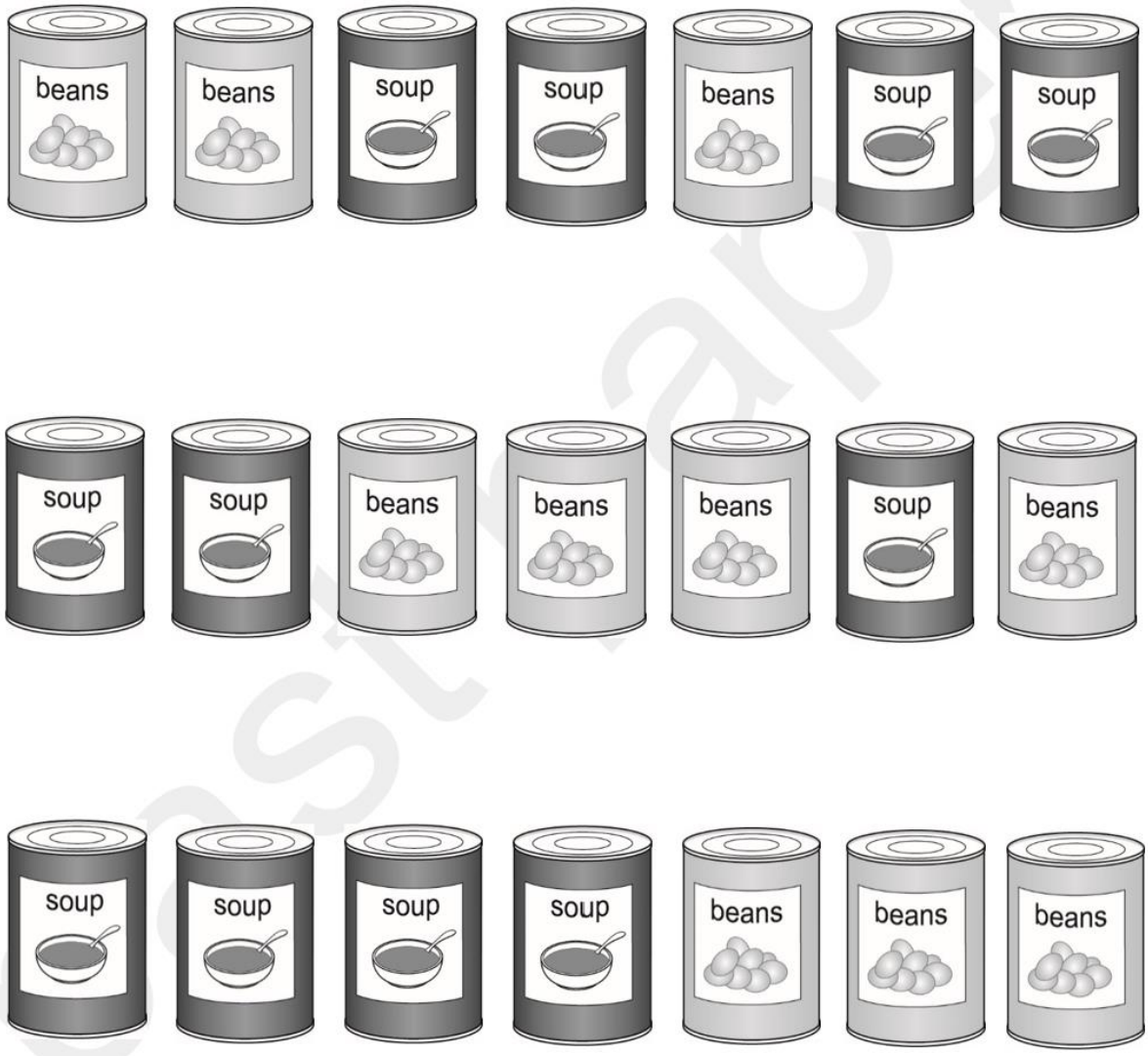

Evie is sorting these tins.

She puts the tins of soup on a shelf.

Tick (✓) the tins she puts on the shelf.

[1 mark]

4.

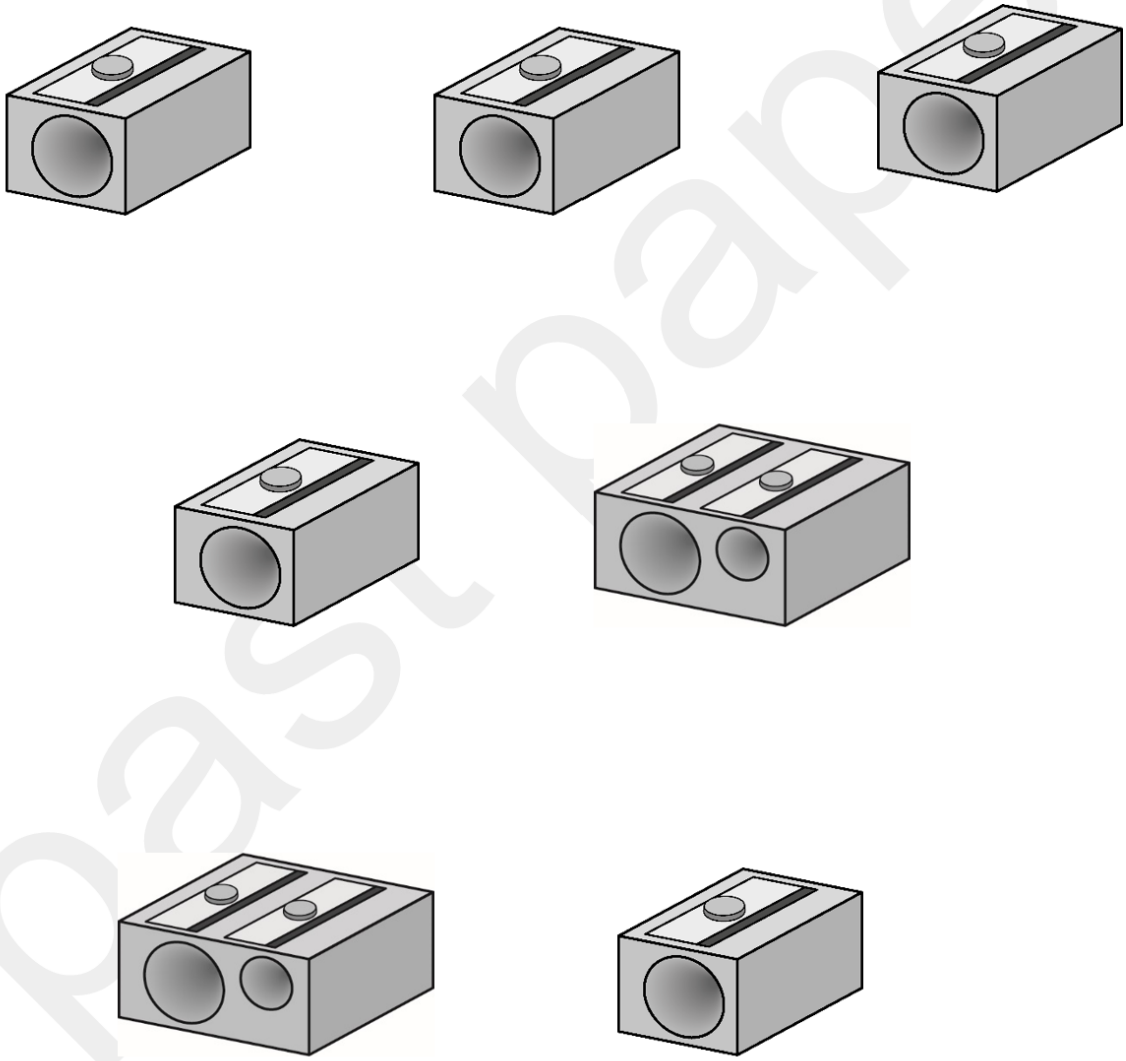

Rosie wants to buy a pencil sharpener with two holes.

Tick (✓) all of the pencil sharpeners she could buy.

[1 mark]

past paper

5.

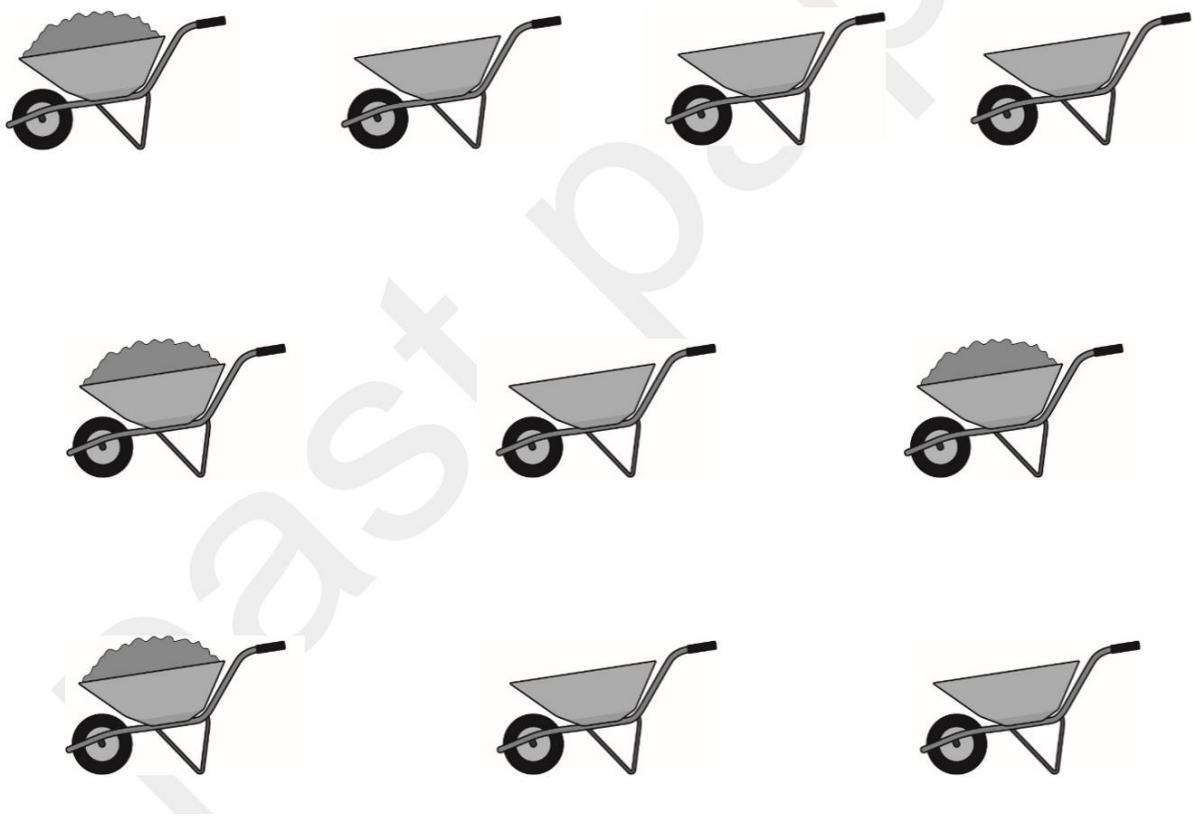

Dylan uses a wheelbarrow to clean the stables.

Tick (✓) all of the wheelbarrows that are full.

[1 mark]

Past paper

City & Guilds

6.

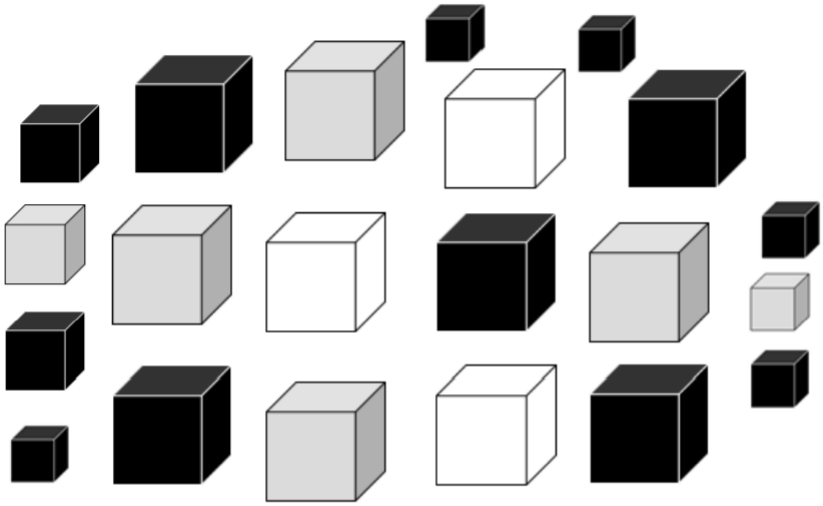

The craft shop sells gift boxes.

Here are the boxes.

The owner asks the shop assistant how many grey gift boxes there are in the shop.

What does the shop assistant tell the owner?

There are…….. grey gift boxes.

1 mark

7.

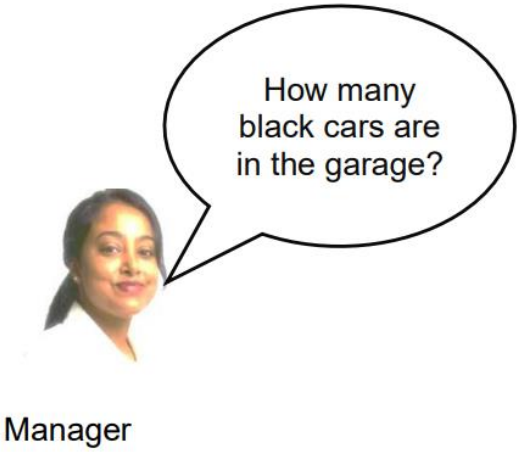

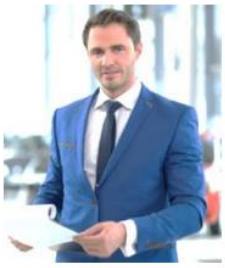

The garage has these cars.

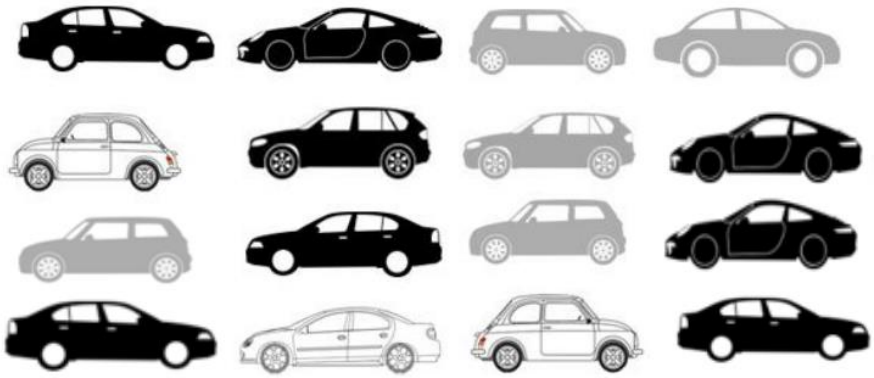

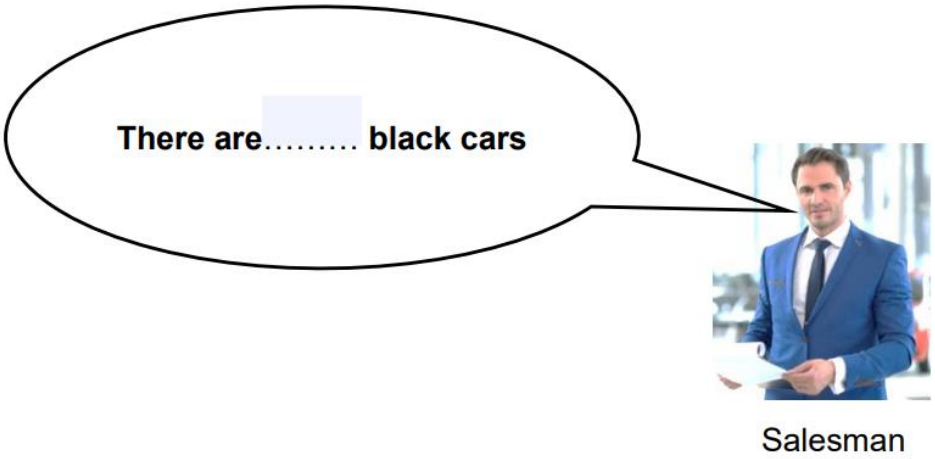

What does the salesman tell the manager?

1 mark