Non-calculator Questions

NCFE

1.

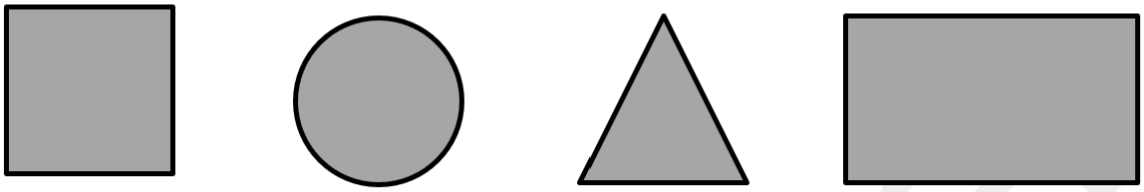

Badges come in different shapes.

Which of these shapes is a circle?

Tick (✓) your answer.

[1 mark]

A ( ) **B ( )** **C ( )** **D ( )**

City & Guilds

2.

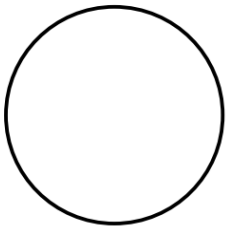

What is the name of this shape?

.....

1 mark

Calculator Questions

Edexcel

1.

Lela needs a table with a square top.

Which table has a square top? (1)

Tick (✔) the correct shape.

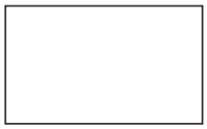

( )

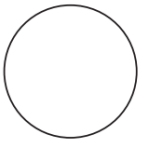

( )

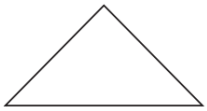

( )

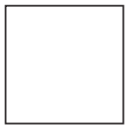

( )

2.

Rita needs a sign for the fun run.

She chooses a sign with the shape of a triangle.

Which shape is a triangle? (1)

Tick (✔) the correct answer.

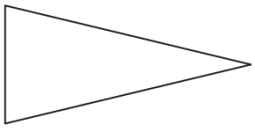

( )

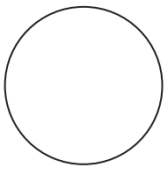

( )

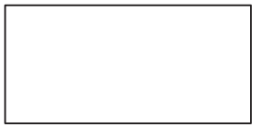

( )

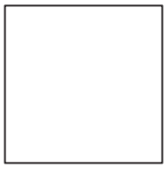

( )

NCFE

3.

Rob drives around the city and sees road signs.

He sees a sign that is round and another sign that is a triangle.

Tick (✓) the signs he sees.

[2 marks]

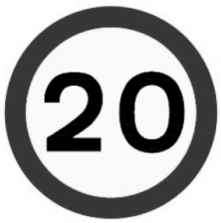

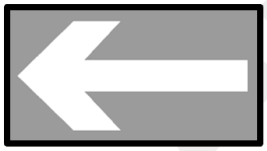

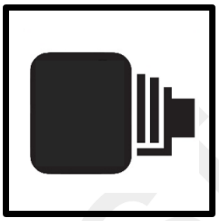

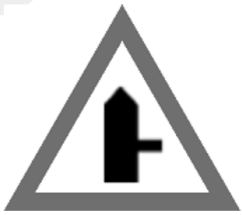

4.

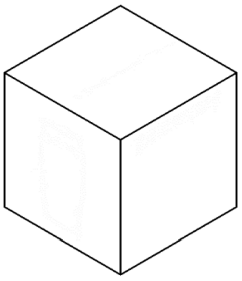

The helmet is in a box.

Name the 3D shape of the box.

[1 mark]

5.

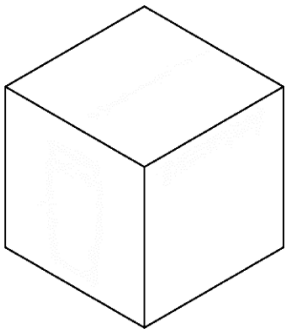

Evie takes some shampoo bottles out of a box.

This is the shape of the box.

What is the name of this 3D shape?

[1 mark]

6.

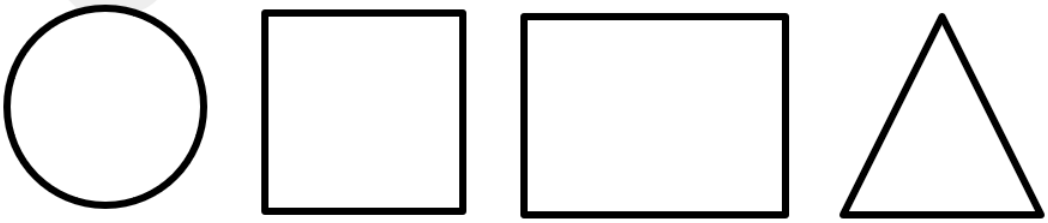

The shape of the computer power button is a triangle.

Which of these shapes is a triangle?

Tick (✓) your answer.

[1 mark]

A ( ) **B ( )** **C ( )** **D ( )**

past paper

7.

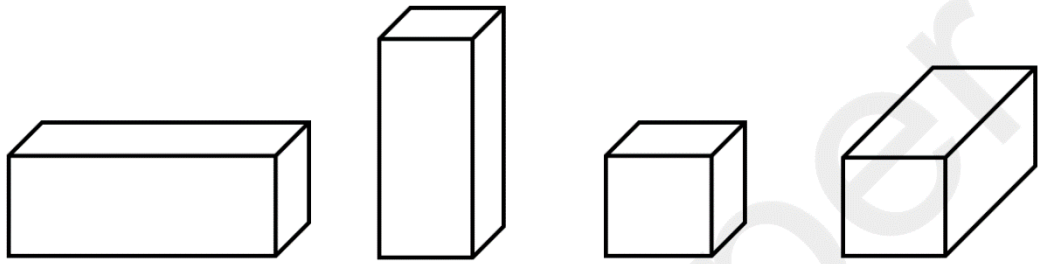

One of the parcels is a cube.

Which of these shapes is a cube?

Tick (✓) your answer.

[1 mark]

A ( ) **B ( )** **C ( )** **D ( )**

8.

Dylan sets up the horse jumps.

Which jump has triangles on it?

Tick (✓) your answer.

[1 mark]

A ( )

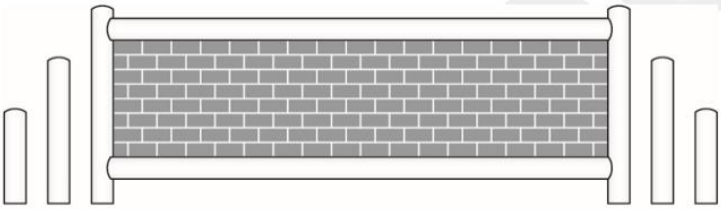

B ( )

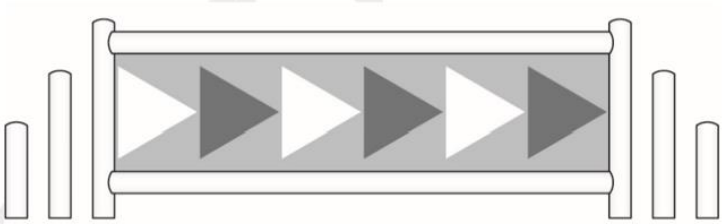

C ( )

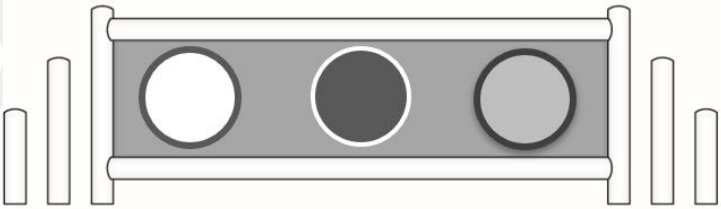

D ( )

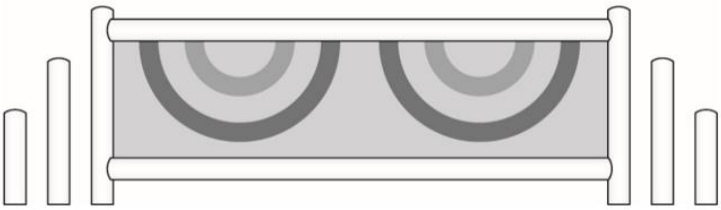

passpaper

City & Guilds

9.

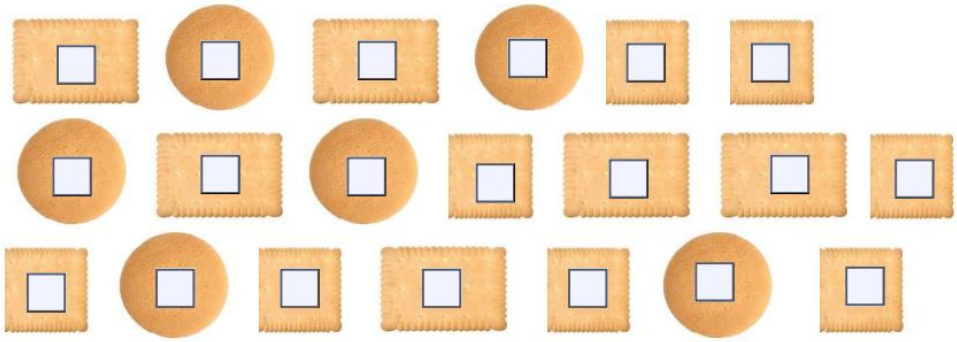

The baker has these biscuits.

Tick the square biscuits the baker needs for the order.

2 marks

10.

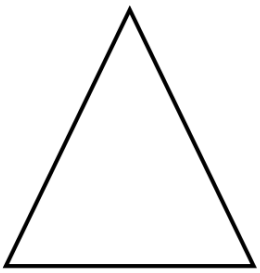

What is the name of this shape?

.....

1 mark

11.

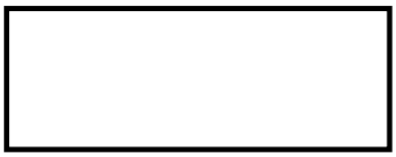

What is the name of this shape?

..... **1 mark**

12.

A woman parks her car in a car park at the airport.

The car park has four zones.

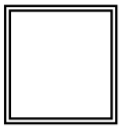	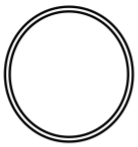	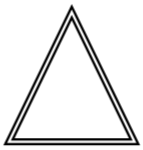	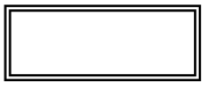
Zone 1	**Zone 2**	**Zone 3**	**Zone 4**

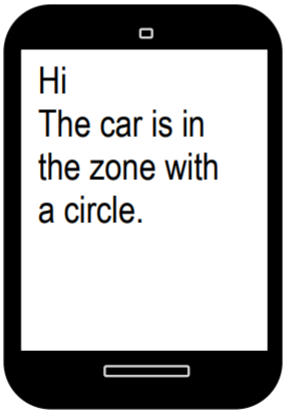

She sends her husband a text message.

Which zone did the woman park in?

Zone..... **1 mark**

13.

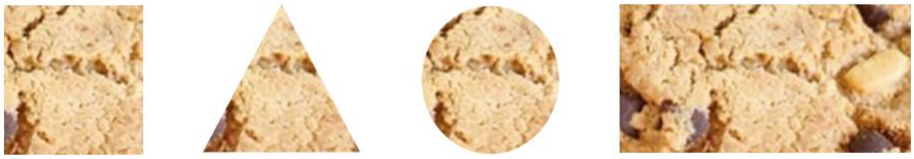

(1 mark)

Tick the biscuit that is the **shape** of a **triangle**.

☐ ☐ ☐ ☐